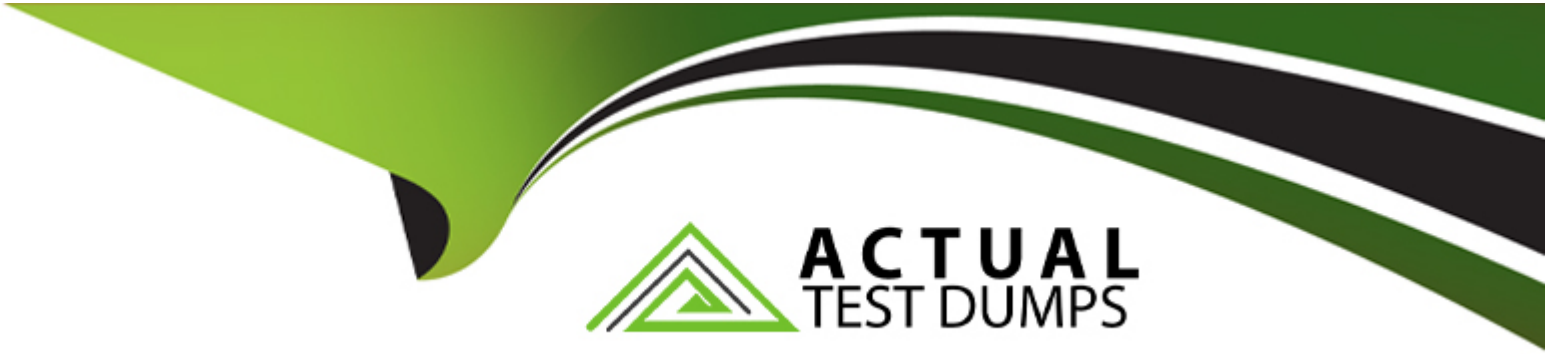

Free Questions for OG0-021 by actualtestdumps

Shared by Brock on 29-01-2024

For More Free Questions and Preparation Resources

Check the Links on Last Page

Question 1

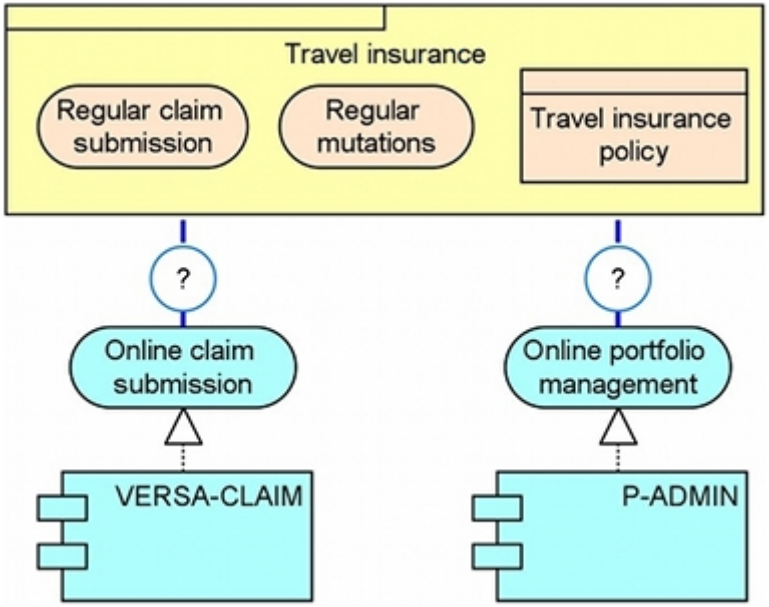

Question Type: MultipleChoice

A travel insurance product offers a combination of non-automated and automated services to customers, as shown in the following diagram.

Which of the following is the correct relationship to be used between the product and the application services?

Options:

A- Product aggregates Application Services

B- Application Services aggregate Product

C- Product realizes Application Services

D- Application Services realize Product

Answer:

A

Question 2

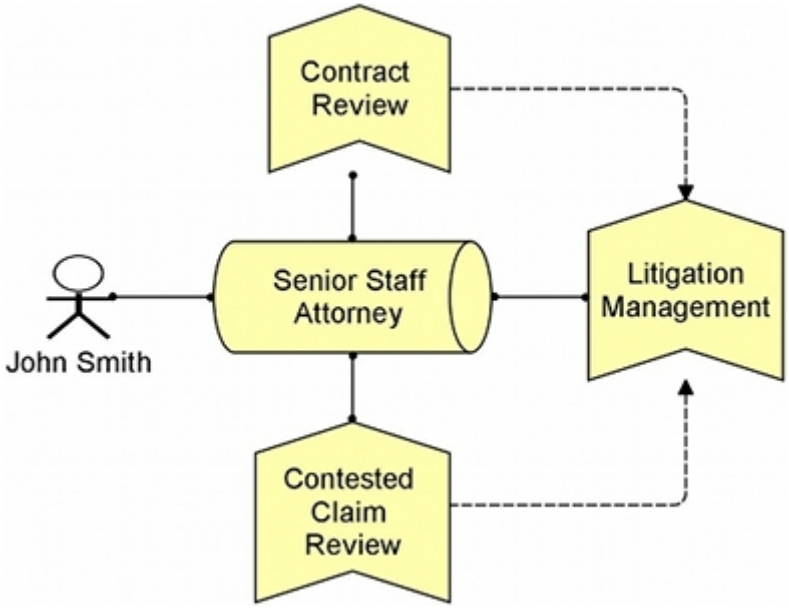

Question Type: MultipleChoice

The following is an example of an ArchiMate Business Function view:

Which stakeholder concerns can Business Function views address?

Options:

A- Identification of competencies, identification of main activities, reduction of complexity

B- Structure, relationships and dependencies between applications

C- Application dependencies, performance, scalability

D- Structures and dependencies of the used data and information

Answer:

A

Question 3

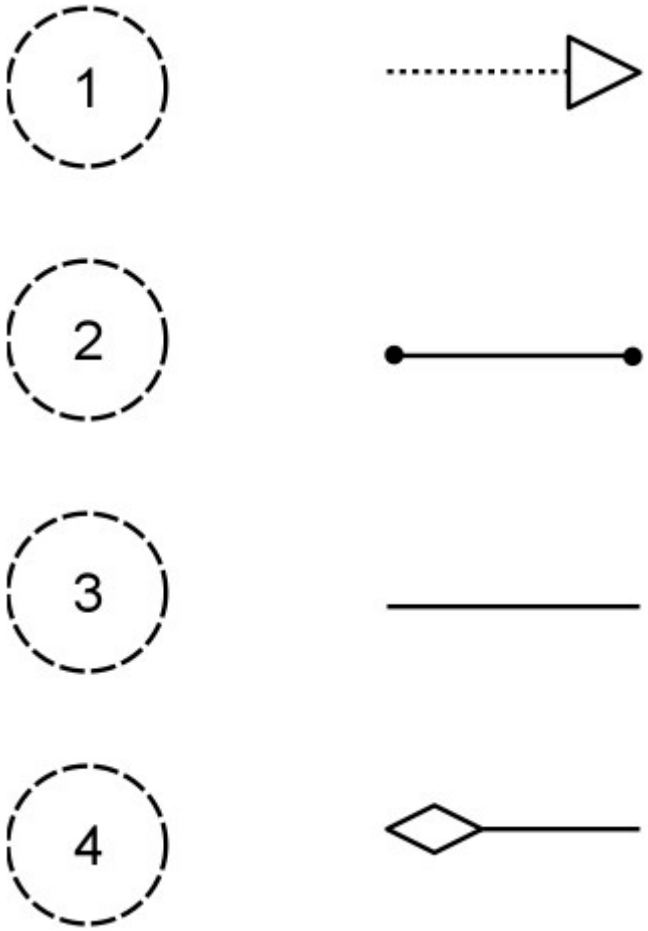

Question Type: MultipleChoice

Consider the following four relationships, in the context of derived structural relationships:

Which of the following answers lists the four relationships ordered from the strongest relationship to the weakest relationship?

Options:

A- 1,2,3,4

B- 1,2,4,3

C- 4,2,1,3

D- 4,1,2,3

Answer:

C

Question 4

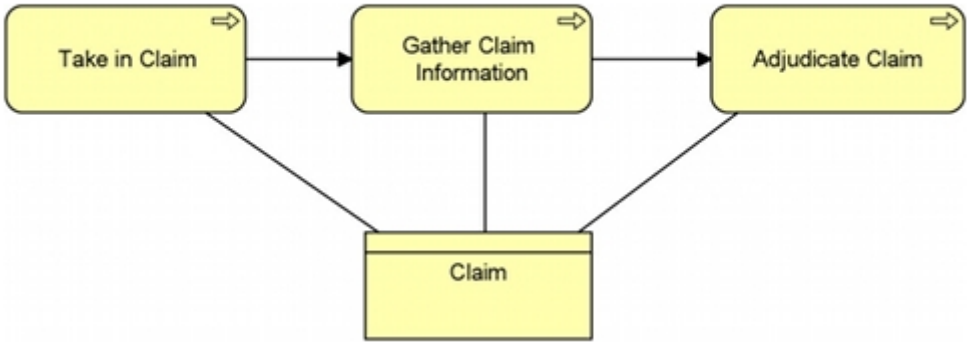

Question Type: MultipleChoice

At ArchiSurance, the Take in Claim process creates a Claim business object, while the remaining processes in the sequence below refer to and update the Claim business object.

Which structural relationship could replace the association relationships in the diagram to more precisely describe how ArchiSurance Claim processes interact with the Claim business object?

Options:

A- Used By

B- Flow

C- Assignment

D- Access

Answer:

D

Question 5

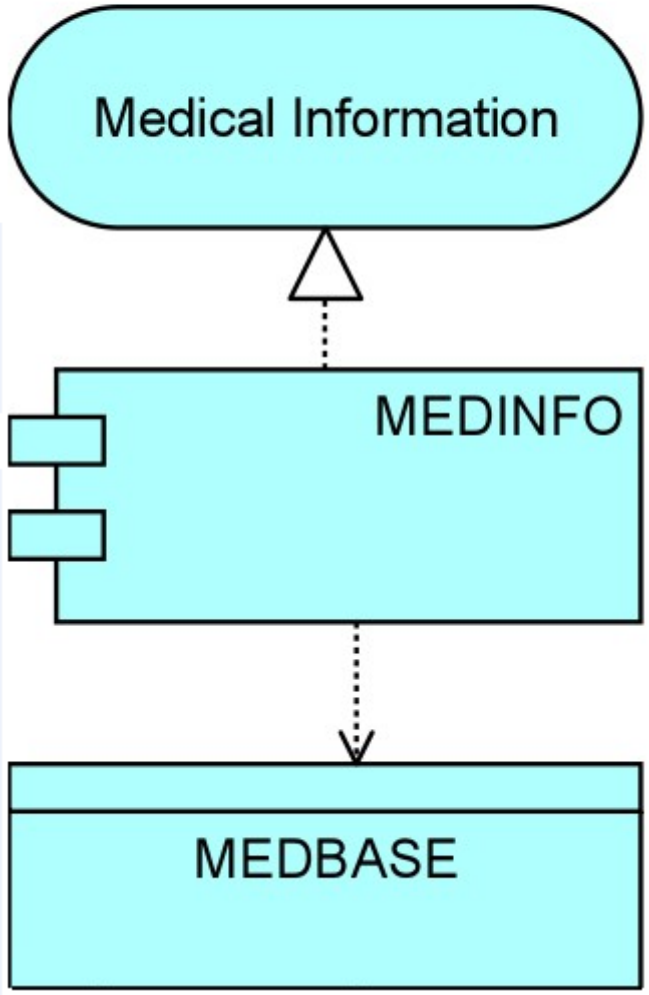

Question Type: MultipleChoice

When settling an injury claim, the PRO-FIT division of ArchiSurance uses a special-purpose system to learn about the extent of the injuries and the cost of treatment. Consider the following diagram:

Medical Information
MEDINFO
MEDBASE

Which of the following answers interprets the diagram most accurately?

Options:

A- The MEDINFO application is used by the Medical Information department, and accesses a data object called MEDBASE

B- The MEDINFO application realizes the Medical information service, and also accesses a data object called MEDBASE

C- The Medical Information application uses a back-er module called MEDINFO to access a data object called MEDBASE

D- The MEDBASE application user MEDINFO middleware to present the Medical Information use interface

Answer:

B

Question 6

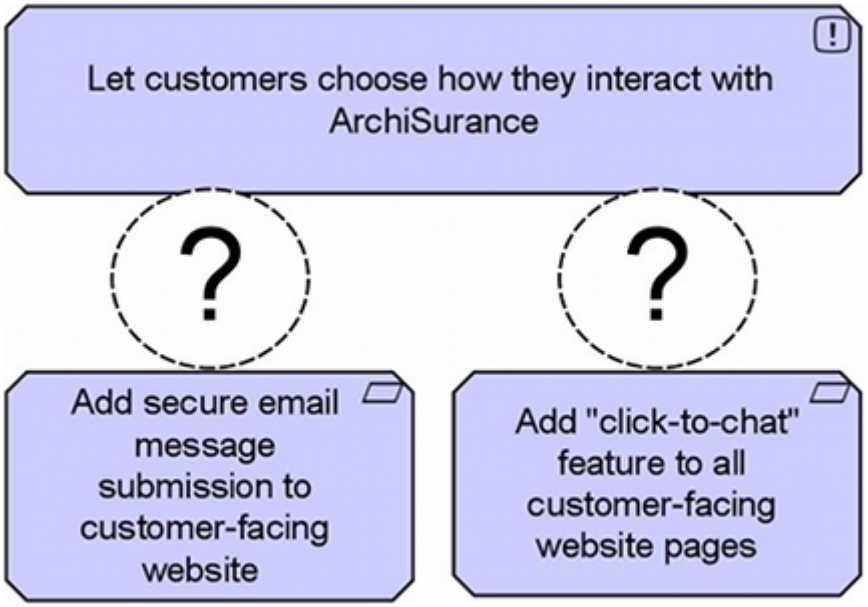

Question Type: MultipleChoice

The following diagram uses ArchiMate Motivation Extension concepts. The concepts at the bottom of the diagram fulfill the concept at the top of the diagram.

What is the correct relationship between the bottom concepts and the top concept to show this situation?

Options:

A- access

B- realize

C- specialize

D- aggregate

Answer:

B

Question 7

Question Type: MultipleChoice

Which of the following answers contain only concepts within the scope of the ArchiMate Motivation extension?

Options:

A- Principle, Requirement, Work Package

B- Business Object, Business Process, Assessment

C- Program, Project, Plateau

D- Stakeholder, Driver, Principle

Answer:

D

Question 8

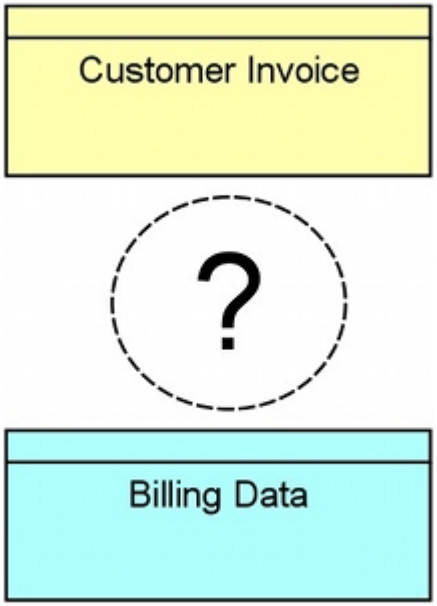

Question Type: MultipleChoice

Billing data is a digital representation of a customer invoice.

Which ArchiMate relationship most closely represents the relationship between the billing data and the customer invoice in the diagram?

Options:

A- The Customer Invoice realizes the Billing Data

B- The Billling Data realizes the Customer Invoice

C- The Customer Invoice uses the Billing Data

D- The Customer Invoice is assigned to the Billing Data

Answer:

B

Question 9

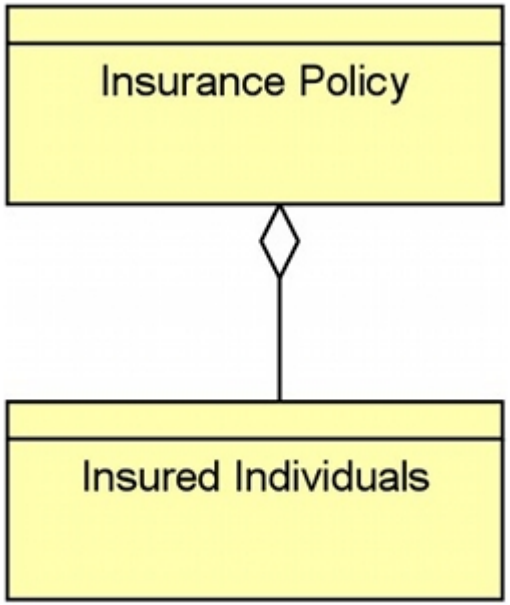

Question Type: MultipleChoice

Consider the following diagram, which shows a relationship between two business objects:

Which of the following best describes the relationship shown in the diagram between Insurance Policy and Insured Individuals?

Options:

A- Insurance policy is composed of insured individuals

B- Insurance policy is used by insured individuals

C- All required information about insured individuals is stored within the insurance policy record

D- Insurance policy groups insured individuals

Answer:

D

Question 10

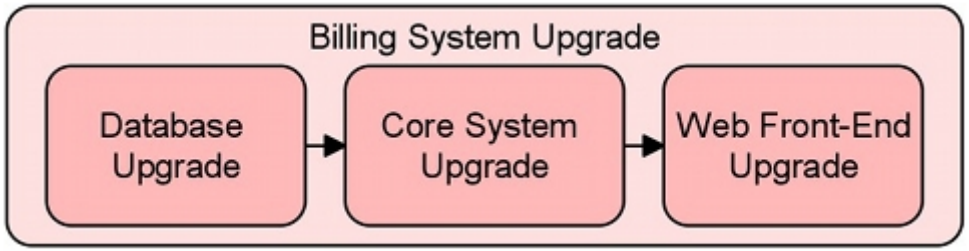

Question Type: MultipleChoice

Consider the following diagram using the Implementation and Migration extension:

Which of the following statements correctly describes the concepts shown in the diagram?

Options:

A- Business processes

B- Plateau and deliverables

C- Project components

D- Work packages

Answer:

D

To Get Premium Files for OG0-021 Visit

https://www.p2pexams.com/products/og0-021

For More Free Questions Visit

https://www.p2pexams.com/the-open-group/pdf/og0-021

20%
DISCOUNT