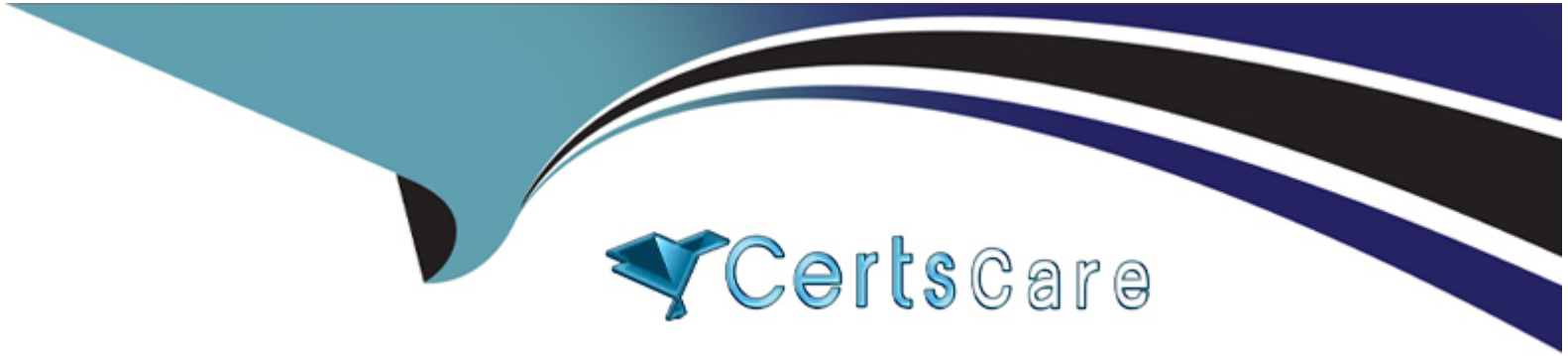

Free Questions for OG0-023 by certscare

Shared by Holmes on 29-01-2024

For More Free Questions and Preparation Resources

Check the Links on Last Page

Question 1

Question Type: MultipleChoice

Consider the following statement:

1. An application component is a self-contained unit of functionality.

2. An application component may perform one or more application functions.

3. The name of an application component should preferably be a noun.

Which of the following answers regarding the statement is correct?

Options:

A- 1 and 2 are correct, 3 is not correct

B- 2 and 3 are correct, 1 is not correct

C- 1 and 3 are correct, 2 is not correct

D- 1, 2 and 3 are all correct

Answer:

D

Question 2

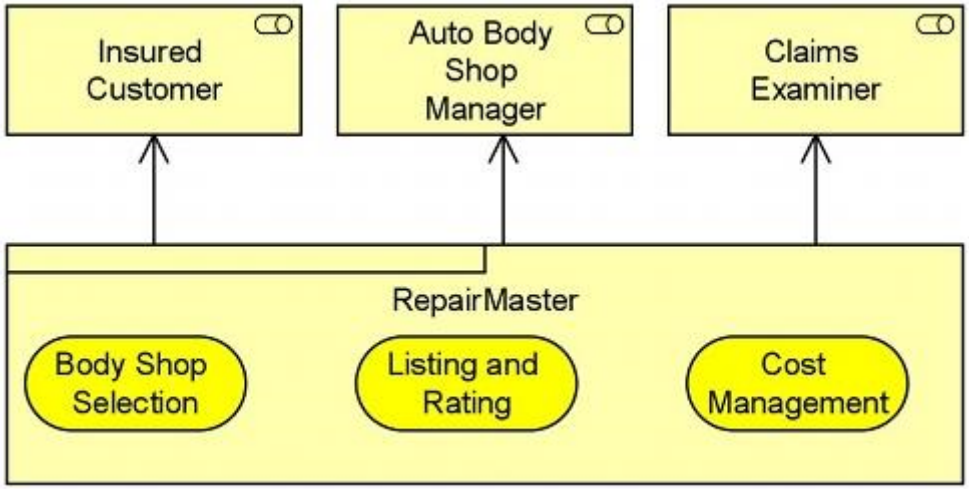

Question Type: MultipleChoice

The PRO-FIT division of ArchiSurance has a new offering that is described by the following diagram:

Which of the following statements most accurately interprets this diagram?

Options:

A- RepairMaster is a business product that includes three services and is used by three different roles

B- RepairMaster is a business service that includes three products and is used by three different business actors

C- RepairMaster is a business object that holds information about three different services, and is accessed by three different roles

D- RepairMaster is a business product that delivers three different kinds of value to the three different roles that use it

Answer:

A

Question 3

Question Type: MultipleChoice

Which ArchiMate viewpoint is most suitable to show the realization of constrains by core elements?

Options:

A- Requirements Realization viewpoint

B- Implementation & Deployment viewpoint

C- Goal Realization viewpoint

D- Motivation viewpoint

Answer:

A

Question 4

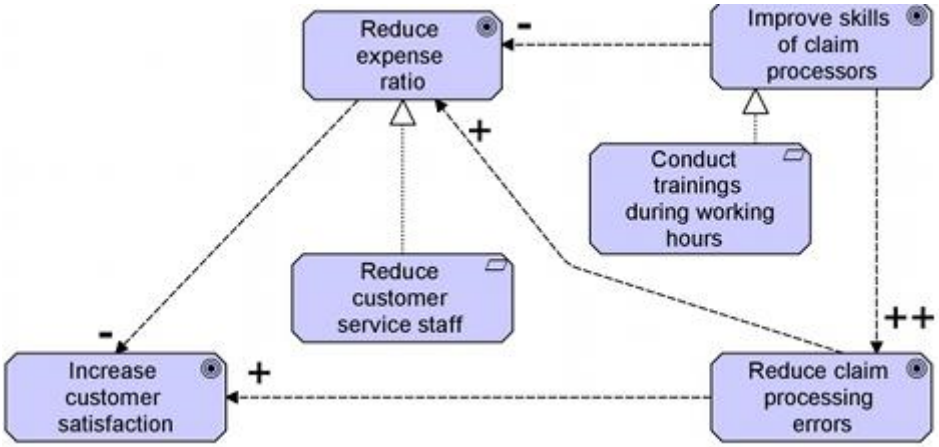

Question Type: MultipleChoice

The following is an example of an ArchiMate Goal Contribution view:

Which goals negatively influence other goals?

Options:

A- Reduce expense ratio and Improve ski I Is of claim processors

B- Reduce customer service staff and Conduct trainings during working hours

C- Reduce claim processing errors and Reduce expense ratio

D- Improve skills of claim processors and Reduce customer service staff

Answer:

A

Question 5

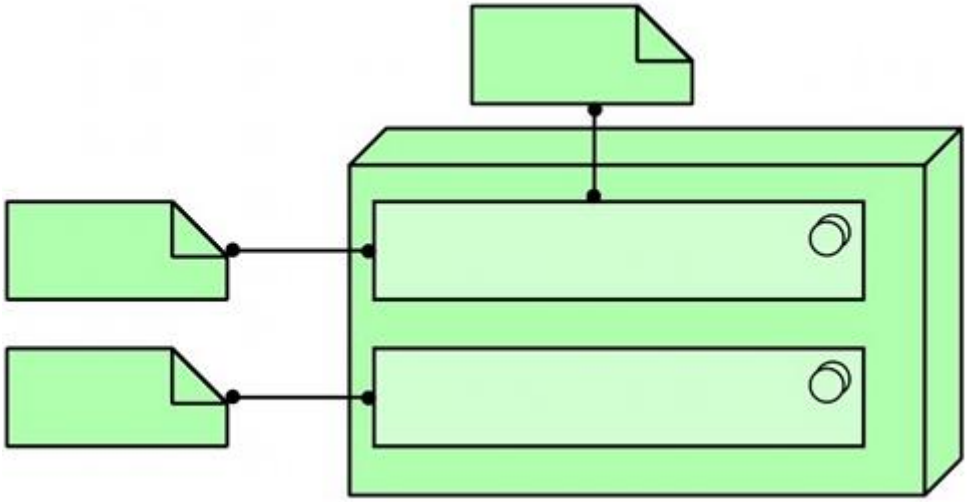

Question Type: MultipleChoice

Consider the following diagram:

Which of the following best describes what this diagram represents?

Options:

A- A device with two system software environments. Two artifacts are deployed in one system software environment, and one artifact is deployed in the other environment

B- A node with two devices. Two artifacts are deployed in one device, and one artifact is deployed in the other device

C- A node with two system software environments. Two artifacts are deployed in one system software environment, and one artifact is deployed in the other environment

D- A node with two application components. Two artifacts are deployed in one application component, and one artifact is deployed in the other components

Answer:

C

Question 6

Question Type: MultipleChoice

What is the definition of a business interface?

Options:

A- A point of access where an application service is made available to the business layer

B- A point of access where a business service is made available to the environment

C- An aggregate of two or more business roles that work together to perform collective behavior

D- A formal or informal agreement that specifies the rights and obligations associated with a business service

Answer:

B

To Get Premium Files for OG0-023 Visit

https://www.p2pexams.com/products/og0-023

For More Free Questions Visit

https://www.p2pexams.com/the-open-group/pdf/og0-023

20%
DISCOUNT