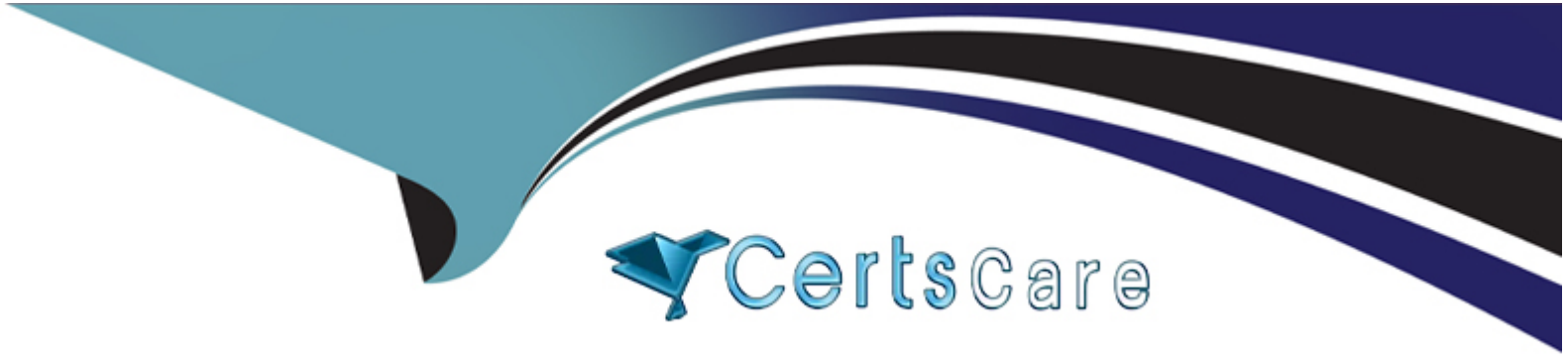

Free Questions for CABA by certscare

Shared by Burgess on 06-06-2022

For More Free Questions and Preparation Resources

Check the Links on Last Page

Question 1

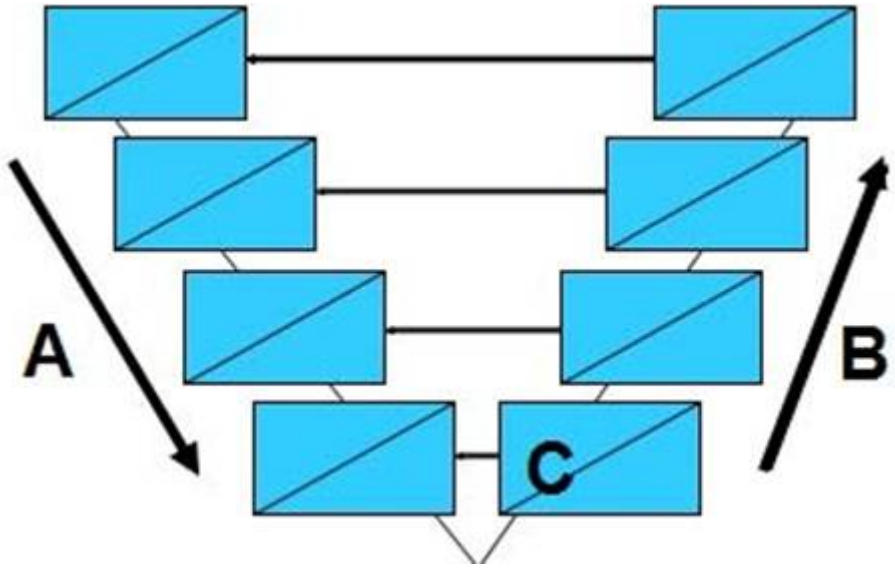

Question Type: MultipleChoice

-- Exhibit -

-- Exhibit -

Using the "V" Model diagram, what type of testing activity is represented by the letter A?

Options:

A- Verification or Static

B- Validation or Dynamic

C- White Box

D- Boundary Analysis

E- User Acceptance Testing

Answer:

A

Question 2

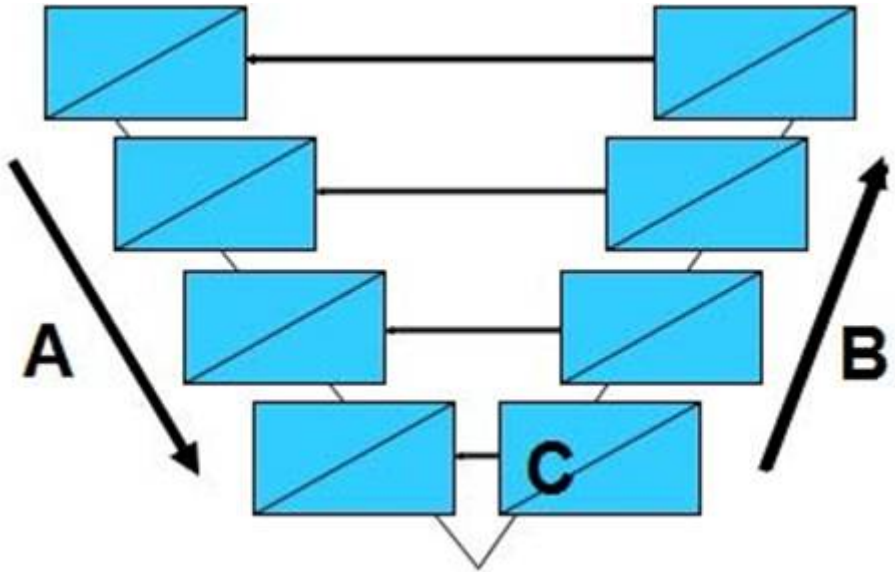

Question Type: **MultipleChoice**

-- Exhibit --

- Exhibit -

Using the "V" Model diagram, what testing phase is represented by the letter C?

Options:

A- Integration

B- Requirements Walkthrough

C- User Acceptance Testing

D- Unit Testing

Answer:

D

Question 3

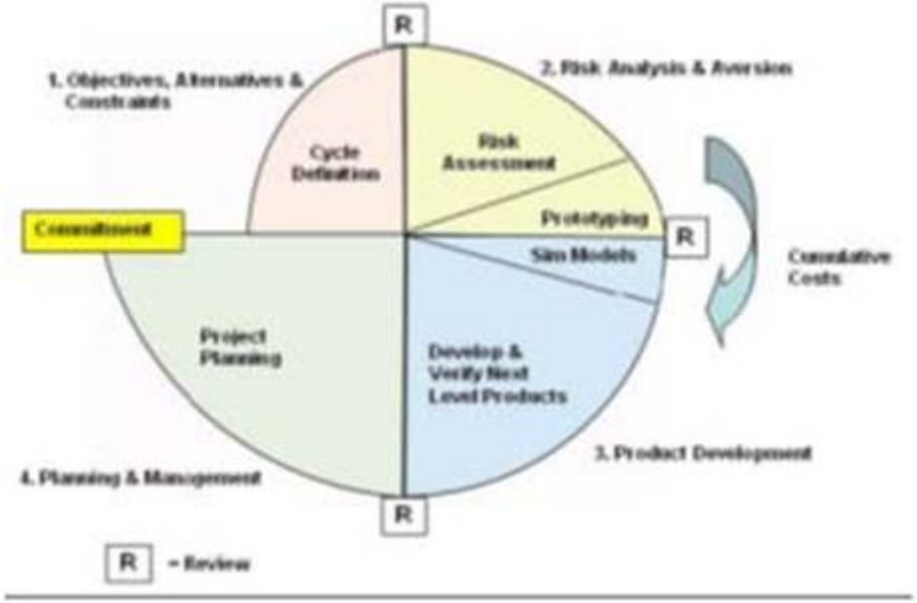

Question Type: MultipleChoice

Exhibit

The diagram is of the _____ Development Model.

Options:

A- Waterfall

B- Iterative

C- Exploratory

D- Spiral

E- None of the above

Answer:

D

Question 4

Question Type: MultipleChoice

-- Exhibit -

INSPECTION DATA				
Project Name	# Requirements Inspected	Hours	Defects Found	Escaped
A	214	12	32	1
B	402	20	84	2
C	47	3	11	0
D	135	6	38	1
E	369	18	91	2
F	95	5	27	0
G	117	6	32	1
H	187	9	52	1
I	256	12	74	1
	1822	91	441	9
	Inspection Rate	20.02	Escape Rate	2.04%

-- Exhibit -

In the table, the column labeled "Number of Requirements Inspected" records a:

Options:

A- Metric

B- Correlation Coefficient

C- Measure

D- Variability Factor

Answer:

C

Question 5

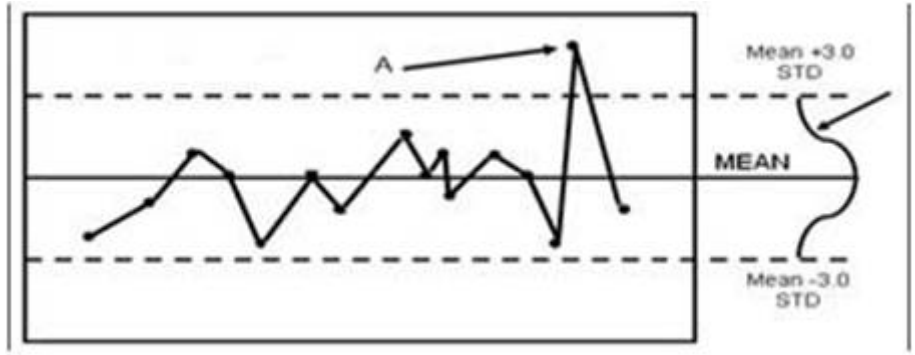

Question Type: MultipleChoice

Exhibit

In the diagram, the arrow labeled A points to an event on the control chart which is:

Options:

A- Under Control

B- Over Control

C- Out of Control

D- In Control

E- Irrelevant

Answer:

C

Question 6

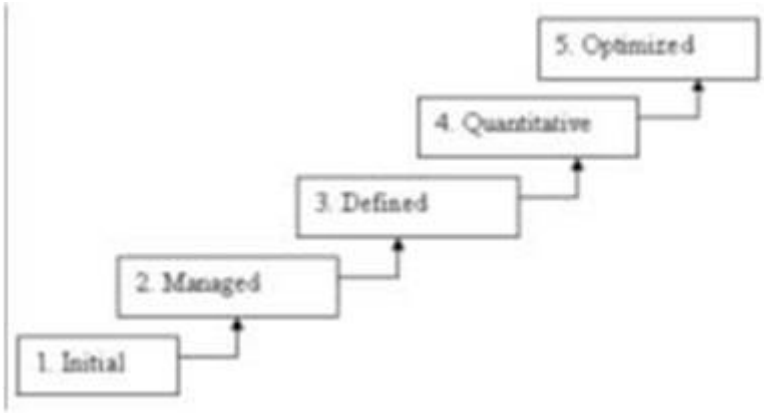

Question Type: MultipleChoice

-- Exhibit -

-- Exhibit -

The diagram is of the:

Options:

A- ISO 9000

B- Malcolm Balridge Model

C- Capability Maturity Model Integrated

D- Process Workbench

E- None of the above

Answer:

C

Question 7

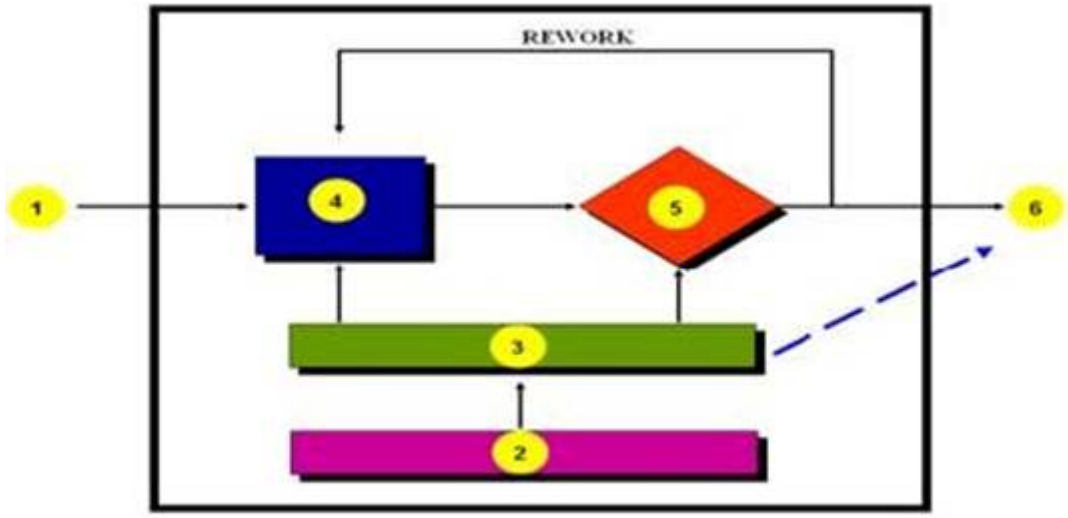

Question Type: MultipleChoice

-- Exhibit -

-- Exhibit -

The diagram is known as a:

Options:

A- ISO Model

B- Program Segment

C- Process Workbench

D- Flow Diagram

Answer:

C

Question 8

Question Type: MultipleChoice

Exhibit

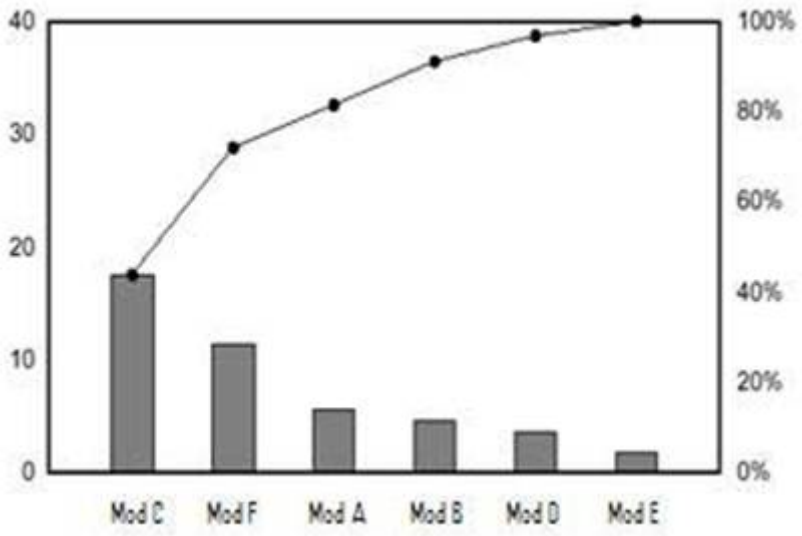

The diagram is what type of chart?

Options:

A- Run Chart

B- Control Chart

C- Affinity Diagram

D- Flow Chart

E- Pareto Chart

Answer:

E

Question 9

Question Type: MultipleChoice

Exhibit

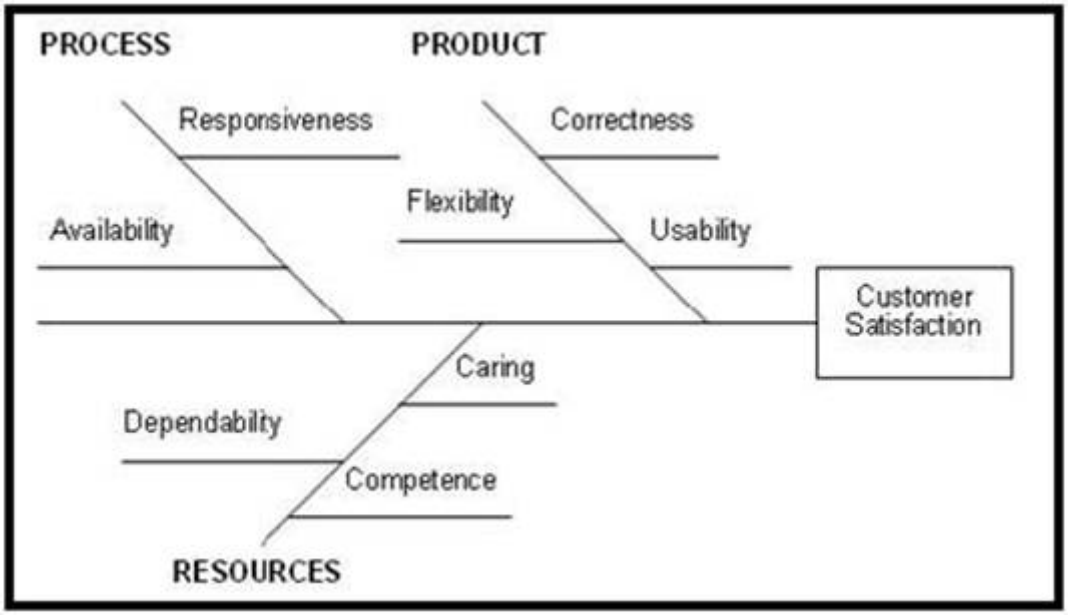

The diagram is a _____.

Options:

A- Control Diagram

B- Affinity Diagram

C- Cause-and-Effect Diagram

D- Pareto Chart

Answer:

C

Question 10

Question Type: MultipleChoice

Subject matter experts participate in the prioritization of the requirements which form the basis of the contract.

Options:

A- True

B- False

Answer:

A

Question 11

Question Type: MultipleChoice

Questions for a telephone interview can be developed using Likert Scale.

Options:

A- True

B- False

Answer:

A

To Get Premium Files for CABA Visit

https://www.p2pexams.com/products/caba

For More Free Questions Visit

https://www.p2pexams.com/software-certifications/pdf/caba

20% DISCOUNT